MATEMATİK

2.SINIF

Cüzdanlardaki paraları hesaplayıp altlarına yazınız.

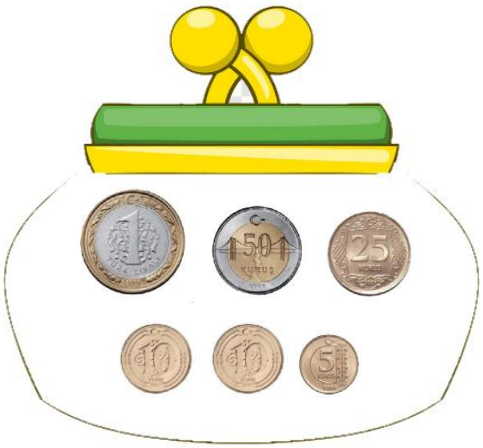

1 TL

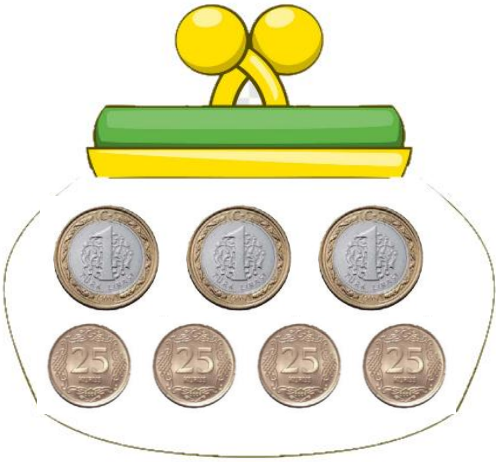

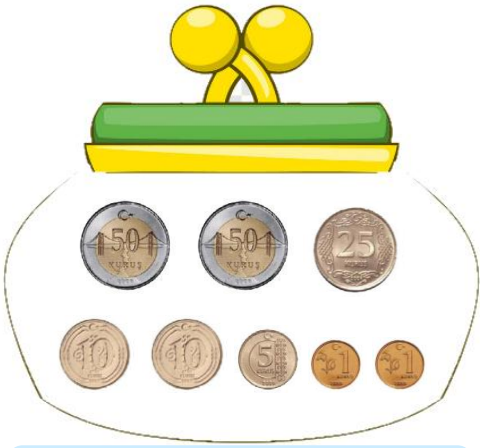

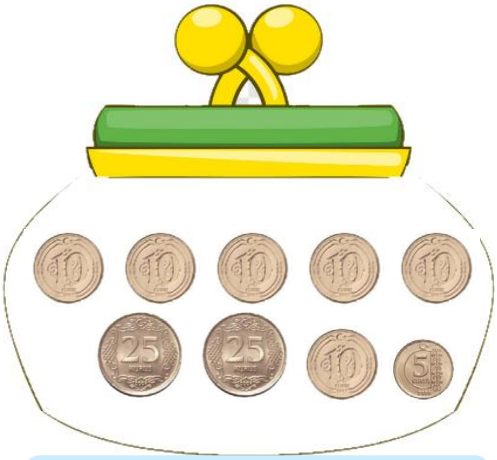

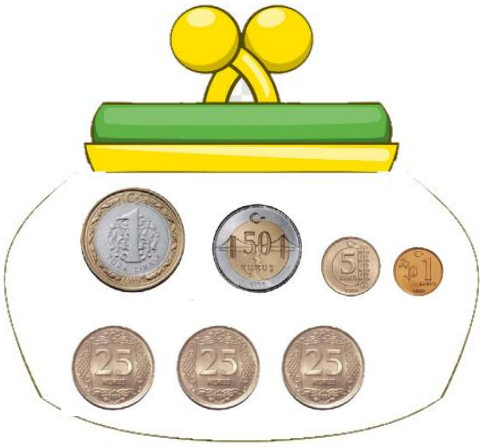

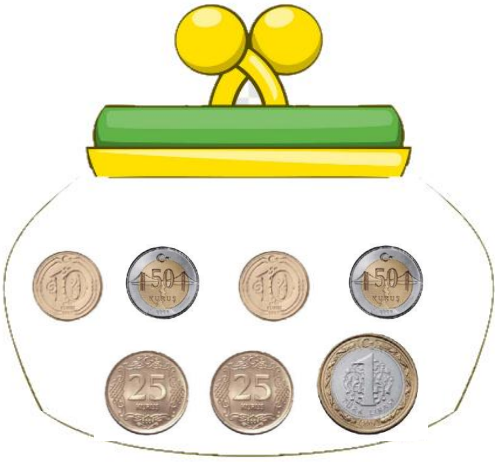

MATEMATİK

2.SINIF

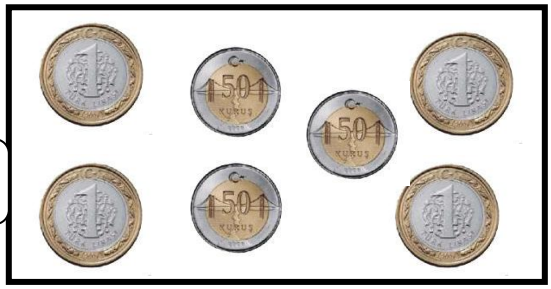

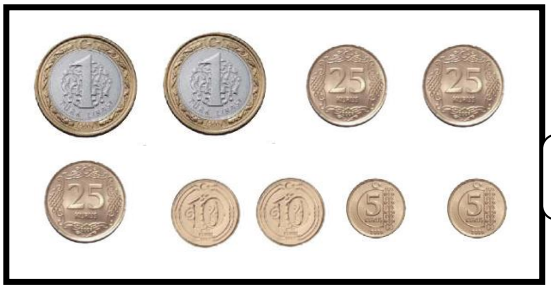

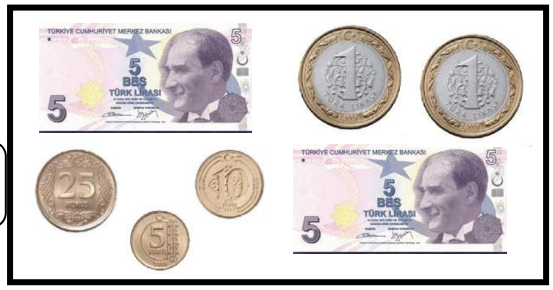

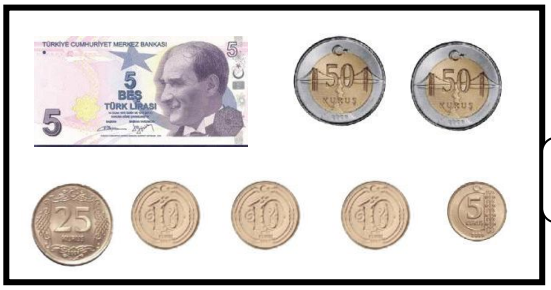

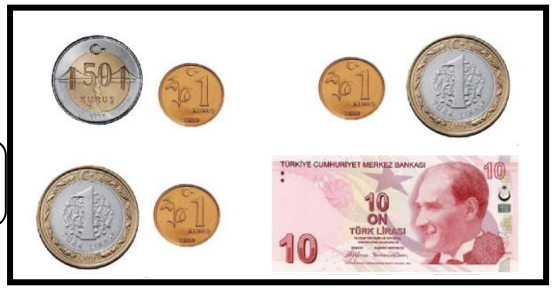

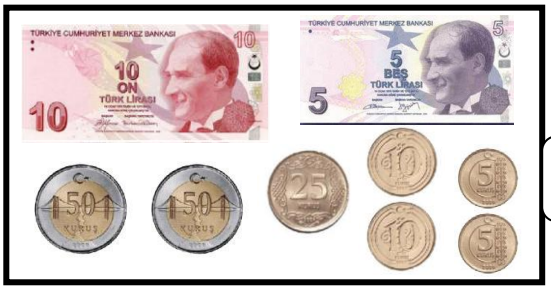

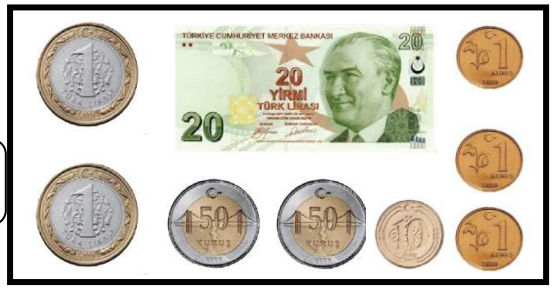

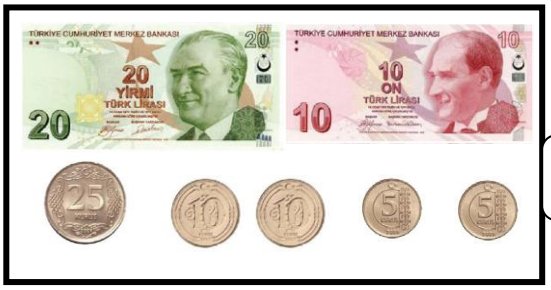

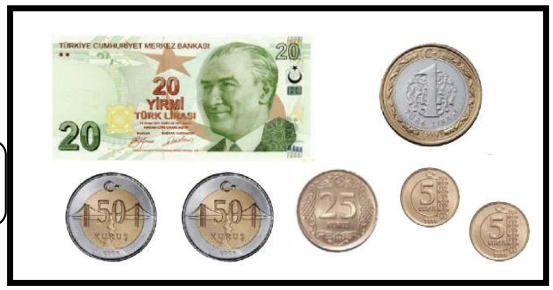

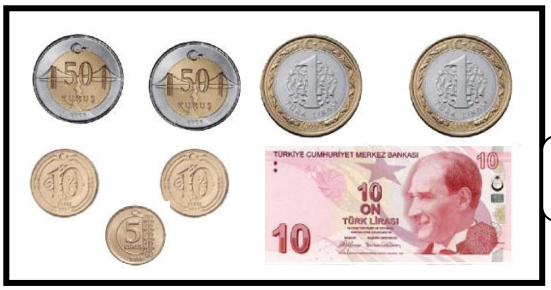

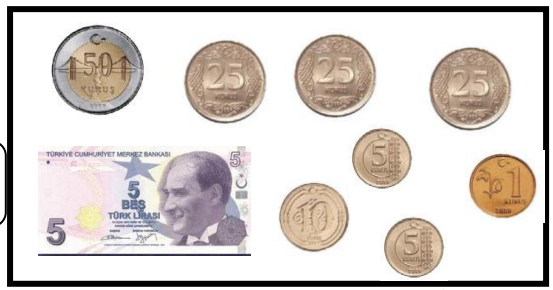

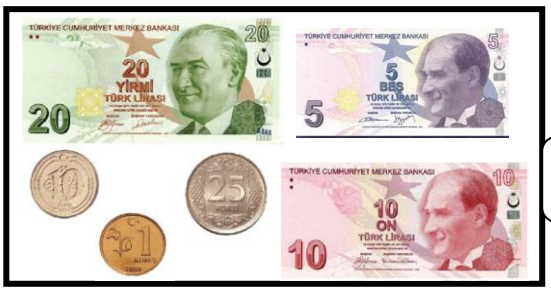

Aşağıdaki çocukların, kaç paraları olduğunu hesaplayınız.